Polygon Shape Worksheet

Directions: For each shape, write the number of sides, the numbers of angles, and the name of the shape. Use the word box to help you name the shape.

Pentagon	Rhombus	Hexagon
Triangle	Rectangle	Octagon

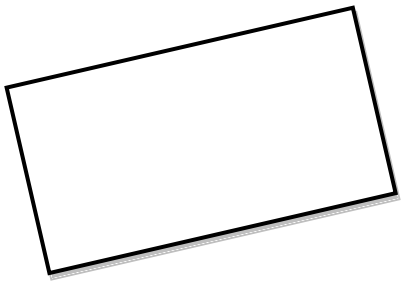	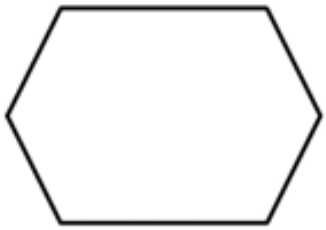	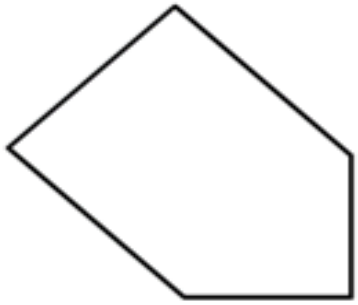
Name of Shape: Sides: Angles:	Name of Shape: Sides: Angles:	Name of Shape: Sides: Angles:
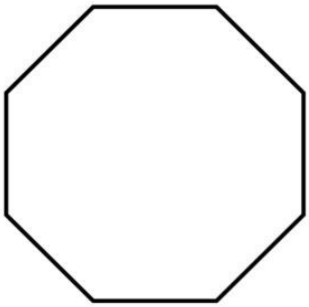	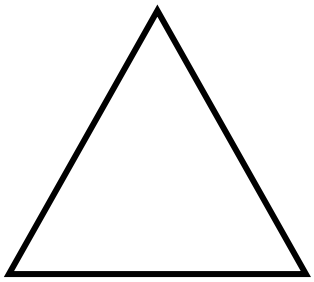	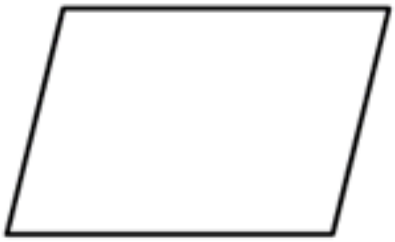
Name of Shape: Sides: Angles:	Name of Shape: Sides: Angles:	Name of Shape: Sides: Angles: