Name _____ Date _____

# WEIGHT LOGIC

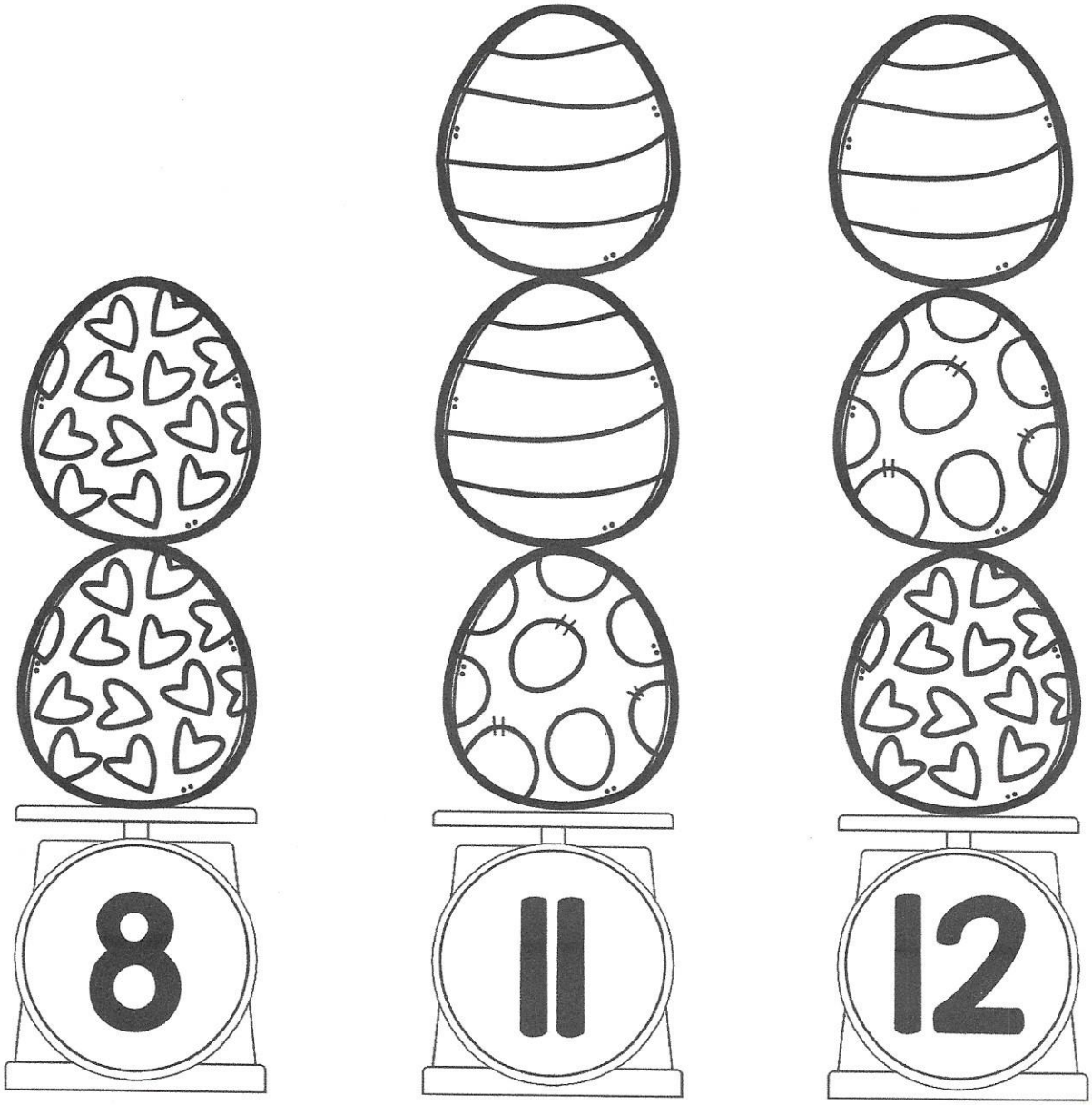

Each symbol has a numerical value. Use the weight on the scales to determine the weight of each egg.

Note: Identical eggs weigh the same amount.

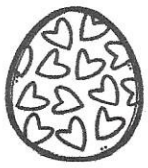 = _____

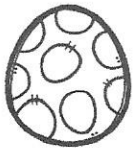 = _____

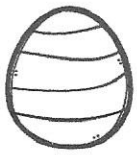 = _____

© The Routty Math Teacher