Name: _____

COUNTING GOLD COINS

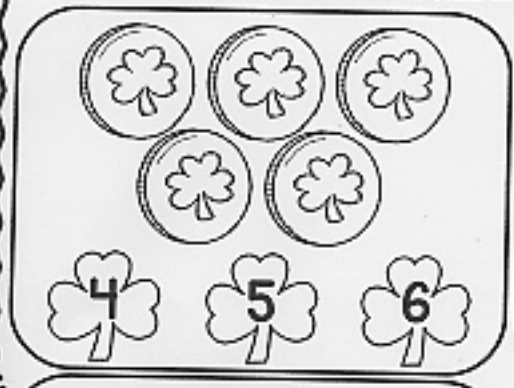

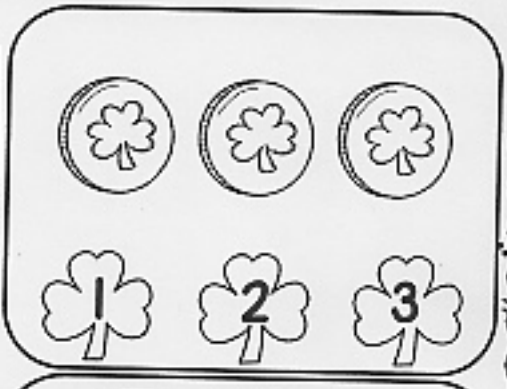

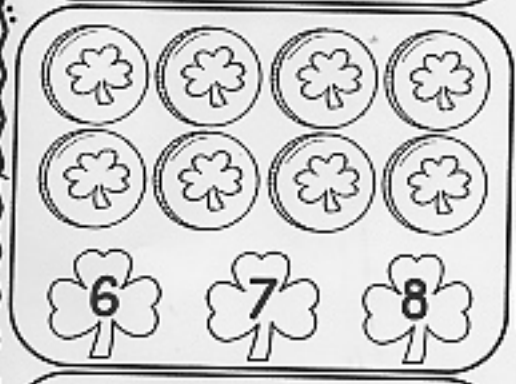

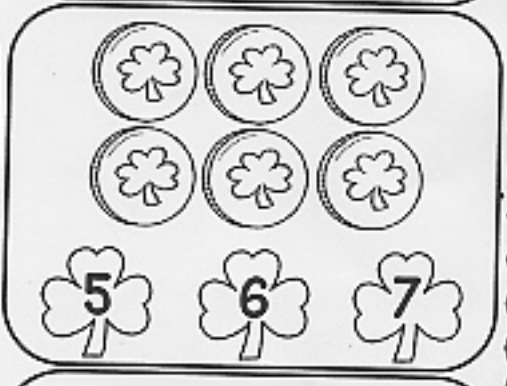

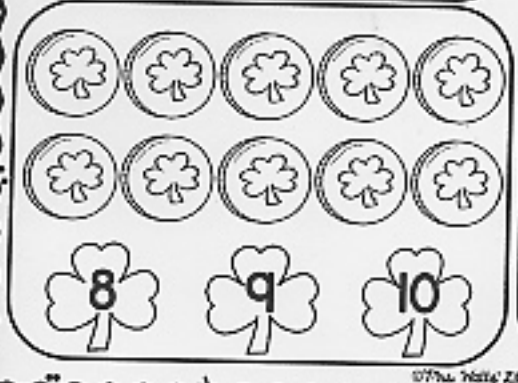

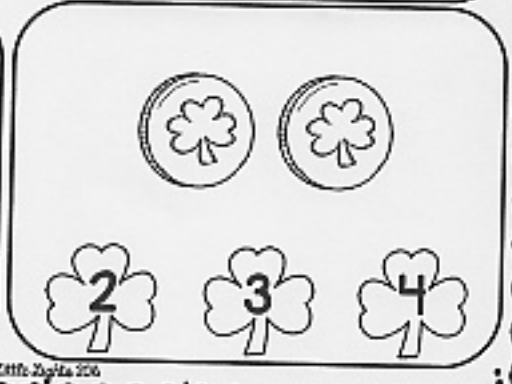

Directions: Count the coins and choose the correct number.

©The Little Little Rights 2006